Possible Solutions

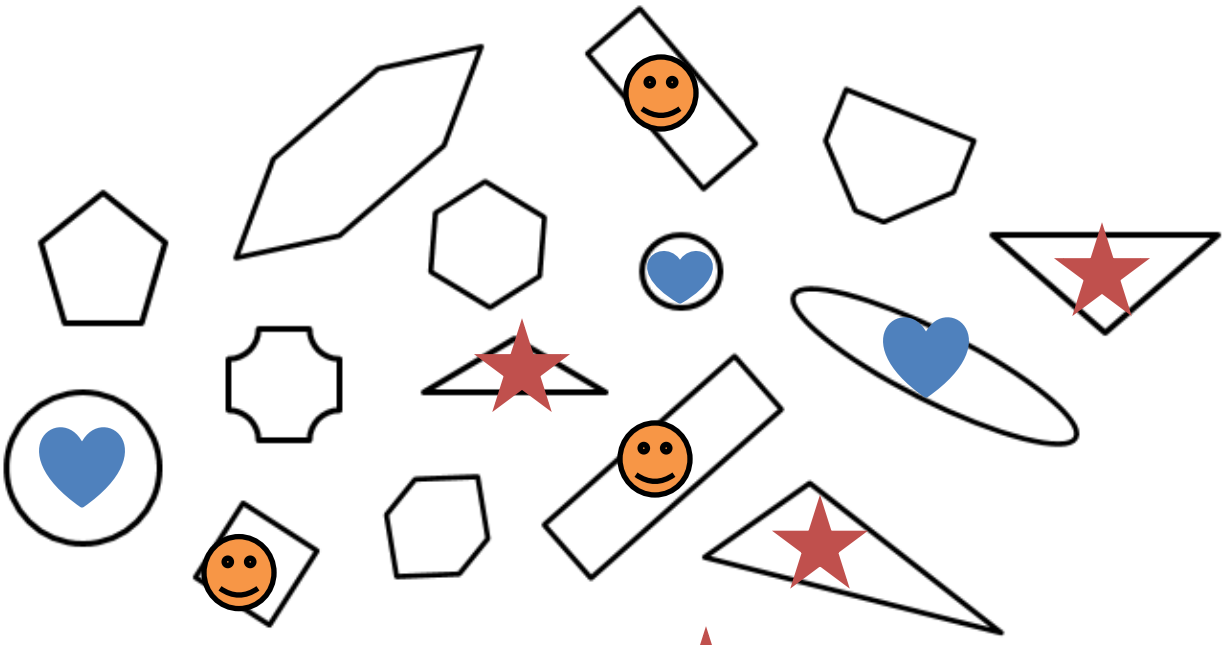

In the shapes shown below, identify the number of triangles, circles, and rectangles.

There are 3 triangles which are identified with a 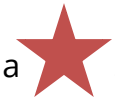 .

There are 3 circles which are identified with a 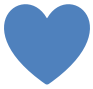 .

There are 3 rectangles which are identified with a 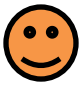 .